Name:_____ Date:_____

Hundreds, Tens, and Ones

Fill in the blanks to show how many hundreds, tens, and ones there are.
Find the secret number.

1)

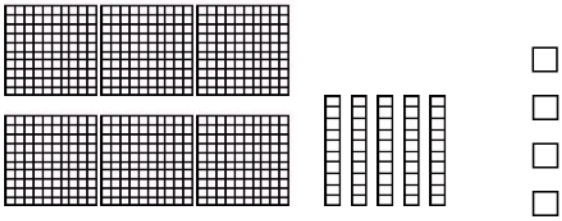

_____ hundreds _____ tens _____ ones

The secret number is

2)

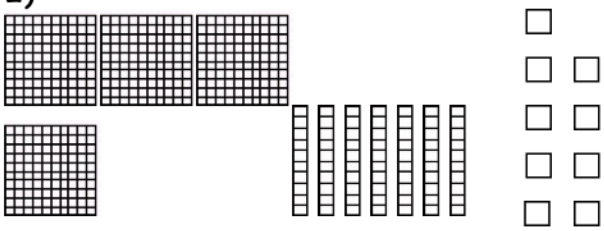

_____ hundreds _____ tens _____ ones

The secret number is

3)

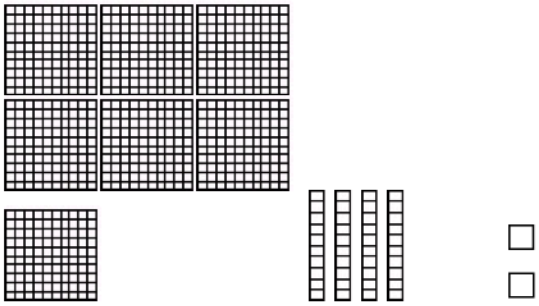

_____ hundreds _____ tens _____ ones

The secret number is

4)

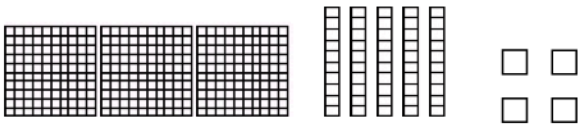

_____ hundreds _____ tens _____ ones

The secret number is

5)

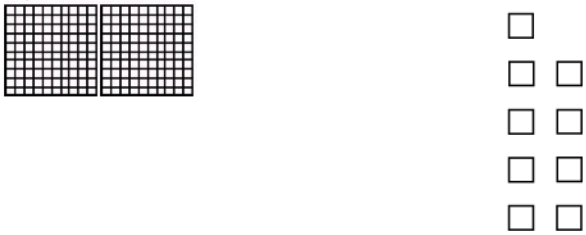

_____ hundreds _____ tens _____ ones

The secret number is

6)

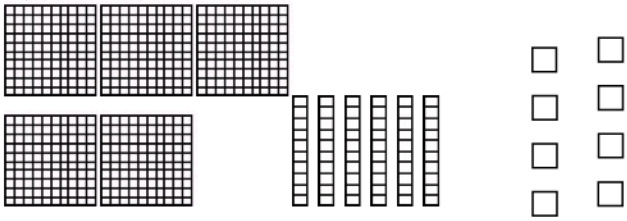

_____ hundreds _____ tens _____ ones

The secret number is

©HaveFunTeaching.com

Name:_____ Date:_____

Hundreds, Tens, and Ones

Answer Key

Fill in the blanks to show how many hundreds, tens, and ones there are.
Find the secret number.

1)

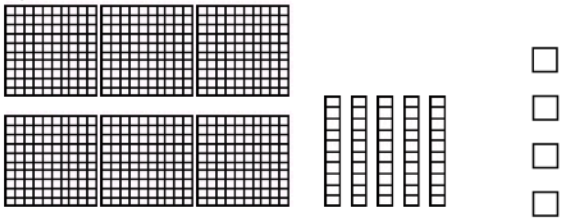

6 hundreds 5 tens 4 ones

The secret number is 654

2)

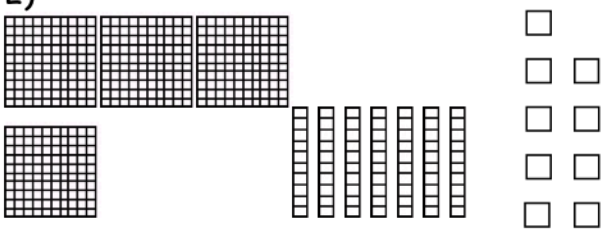

4 hundreds 7 tens 9 ones

The secret number is 479

3)

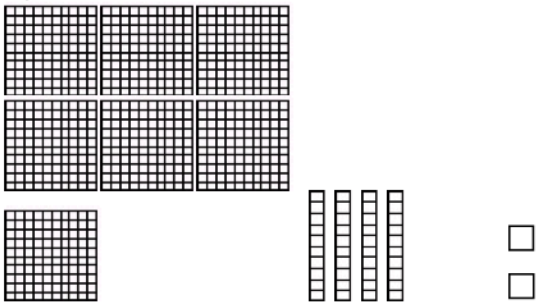

7 hundreds 4 tens 2 ones

The secret number is 742

4)

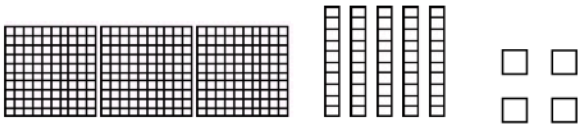

3 hundreds 5 tens 4 ones

The secret number is 354

5)

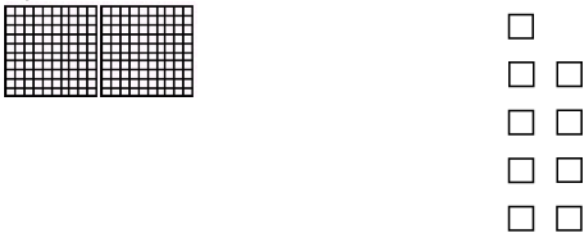

2 hundreds 0 tens 9 ones

The secret number is 209

6)

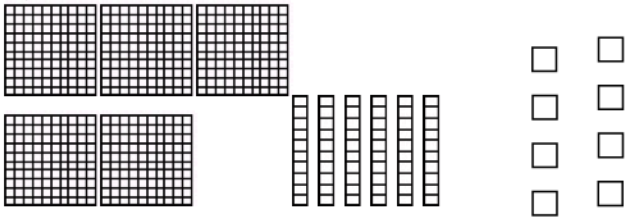

5 hundreds 6 tens 8 ones

The secret number is 568

©HaveFunTeaching.com

Name:_____ Date:_____

Hundreds, Tens, and Ones

Fill in the blanks to show how many hundreds, tens, and ones there are.
Find the secret number.

1)

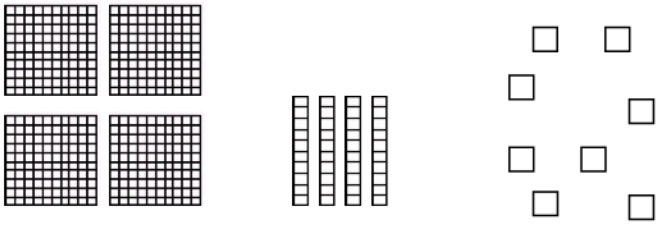

_____ hundreds _____ tens _____ ones

The secret number is

2)

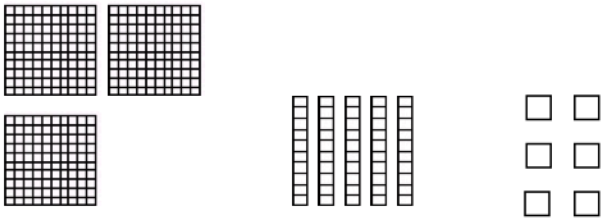

_____ hundreds _____ tens _____ ones

The secret number is

3)

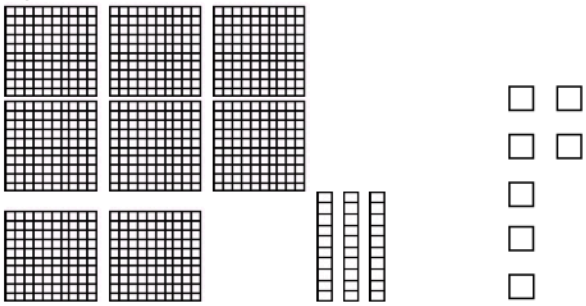

_____ hundreds _____ tens _____ ones

The secret number is

4)

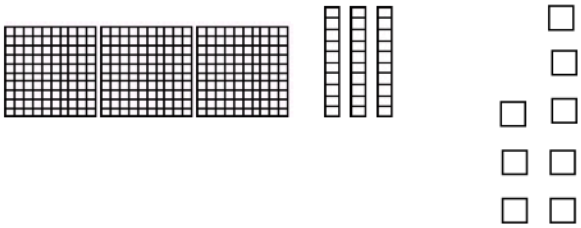

_____ hundreds _____ tens _____ ones

The secret number is

5)

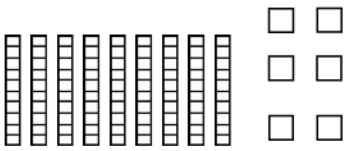

_____ hundreds _____ tens _____ ones

The secret number is

6)

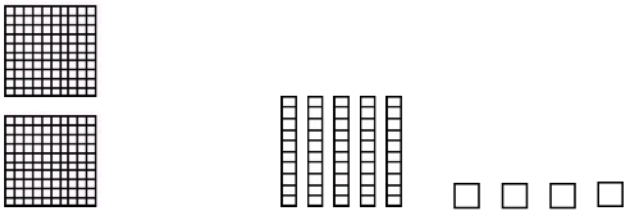

_____ hundreds _____ tens _____ ones

The secret number is

©HaveFunTeaching.com

Name:_____ Date:_____

Hundreds, Tens, and Ones

Answer Key

Fill in the blanks to show how many hundreds, tens, and ones there are.
Find the secret number.

1)

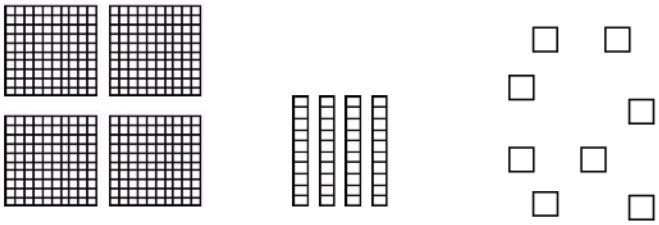

4 hundreds 4 tens 8 ones

The secret number is **448**

2)

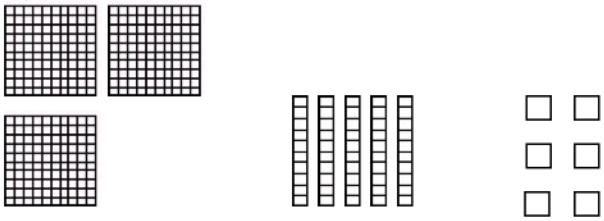

3 hundreds 5 tens 6 ones

The secret number is **356**

3)

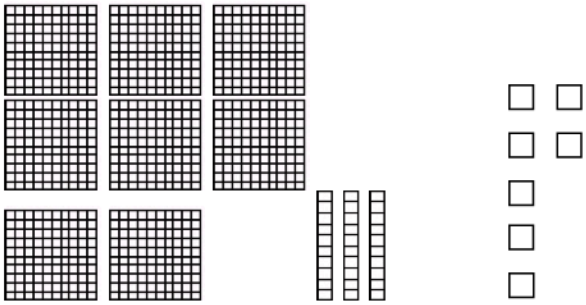

8 hundreds 3 tens 7 ones

The secret number is **837**

4)

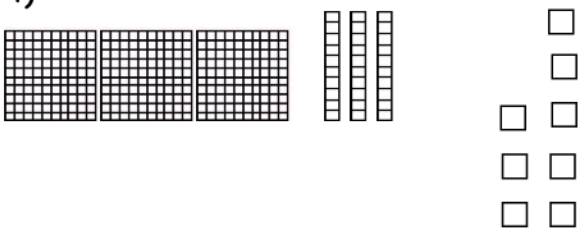

3 hundreds 3 tens 8 ones

The secret number is **338**

5)

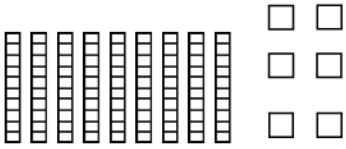

0 hundreds 9 tens 6 ones

The secret number is **96**

6)

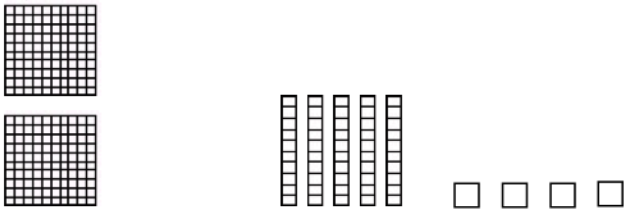

2 hundreds 5 tens 4 ones

The secret number is **254**

©HaveFunTeaching.com