Missing Number

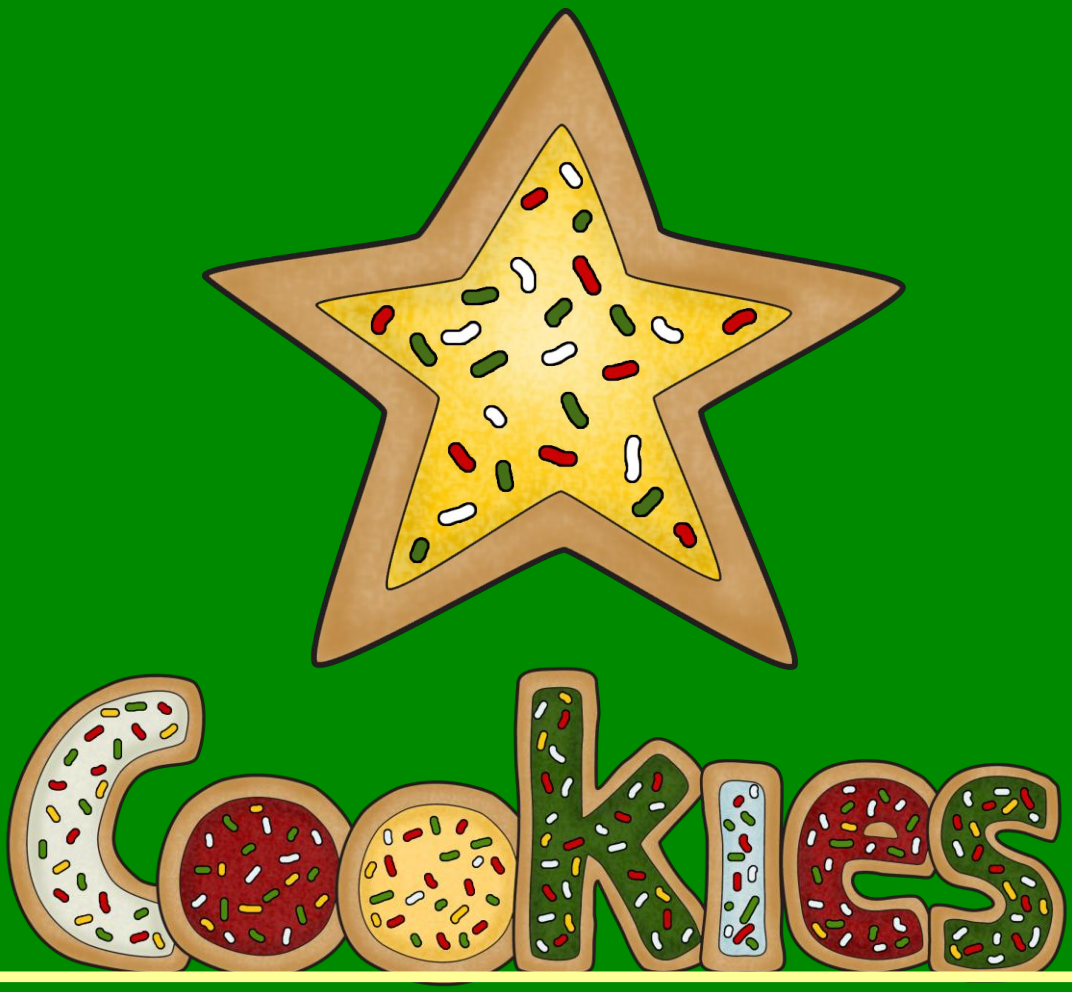

Directions:

- ☆ Use the 100's board to find the missing numbers.
- ☆ Record answers on the recording sheet as you go, filling in the missing numbers.

Graphics @ Scrappin Doodles

1

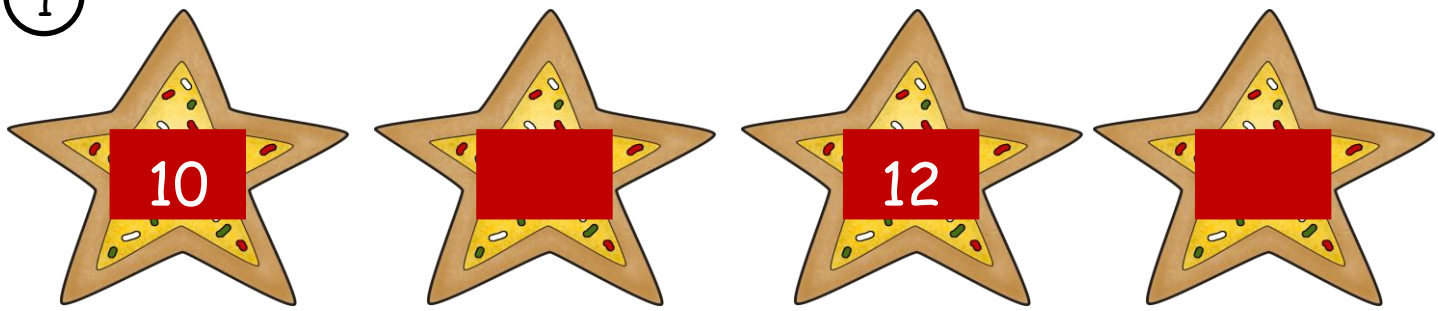

www.HaveFunTeaching.com

2

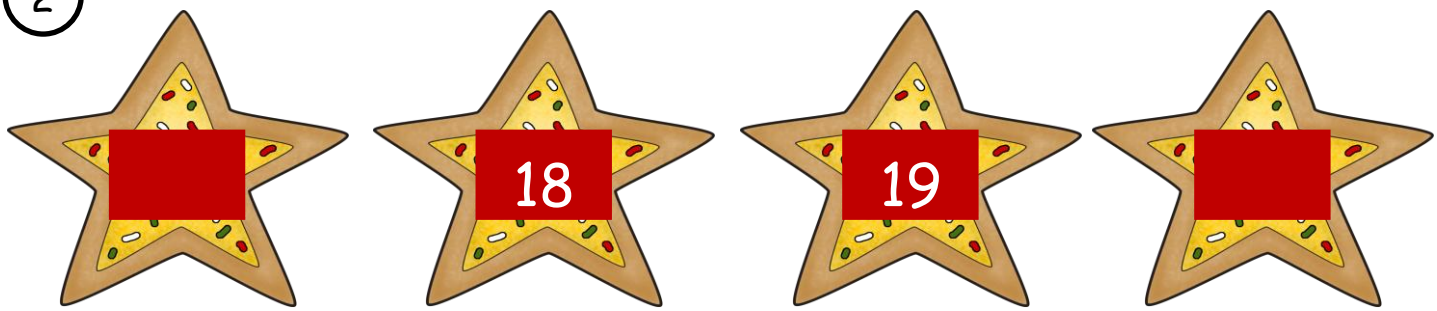

3

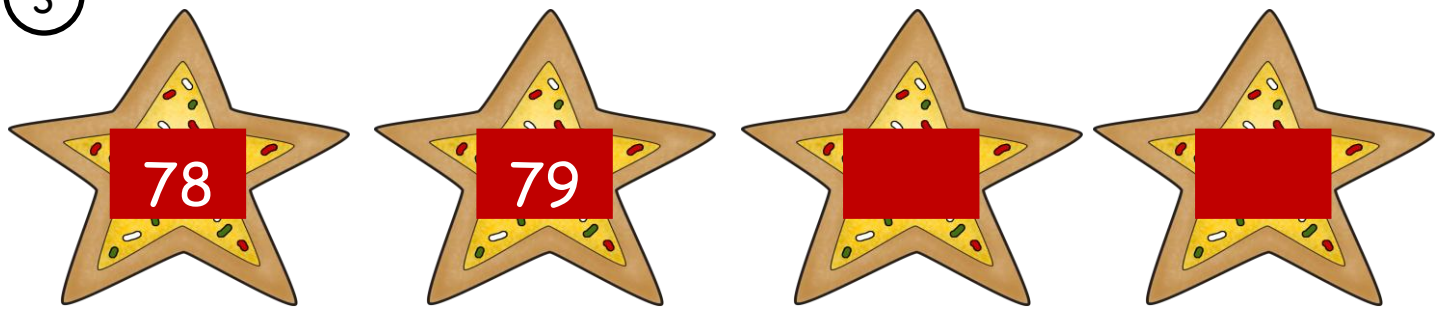

www.HaveFunTeaching.com

4

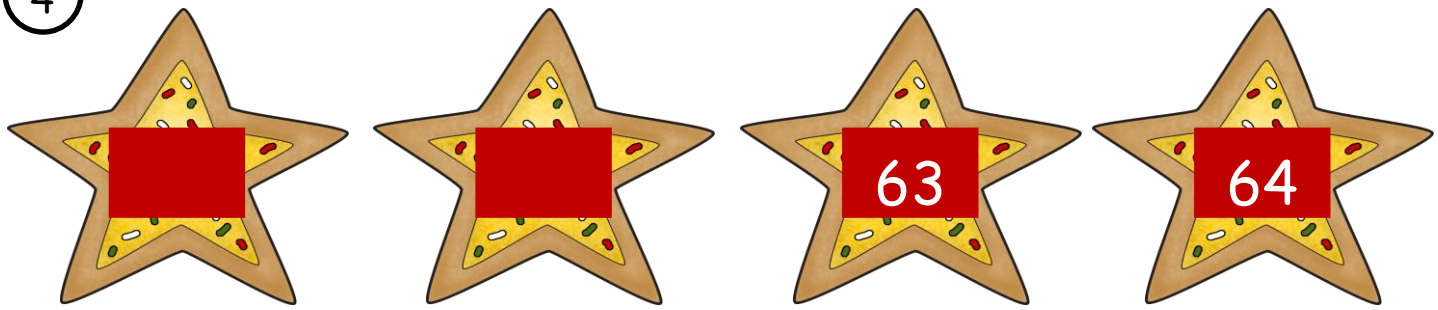

5

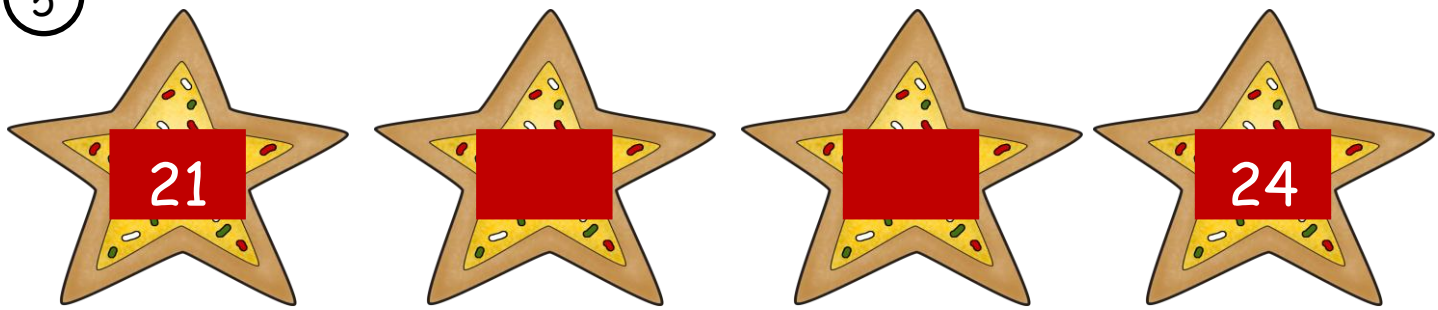

www.HaveFunTeaching.com

6

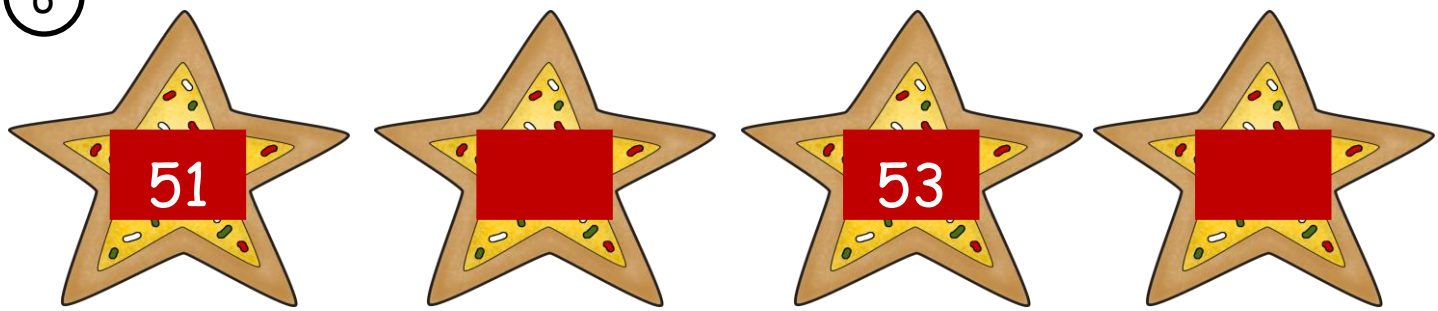

7

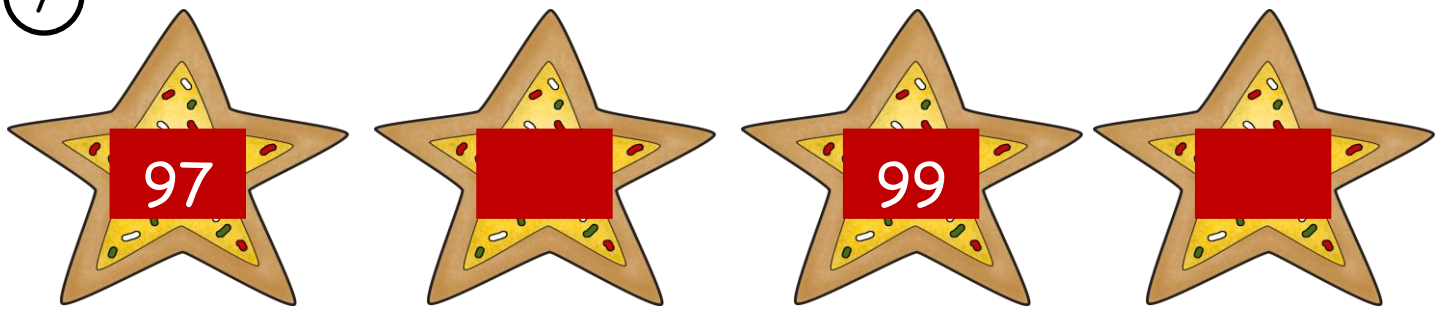

www.HaveFunTeaching.com

8

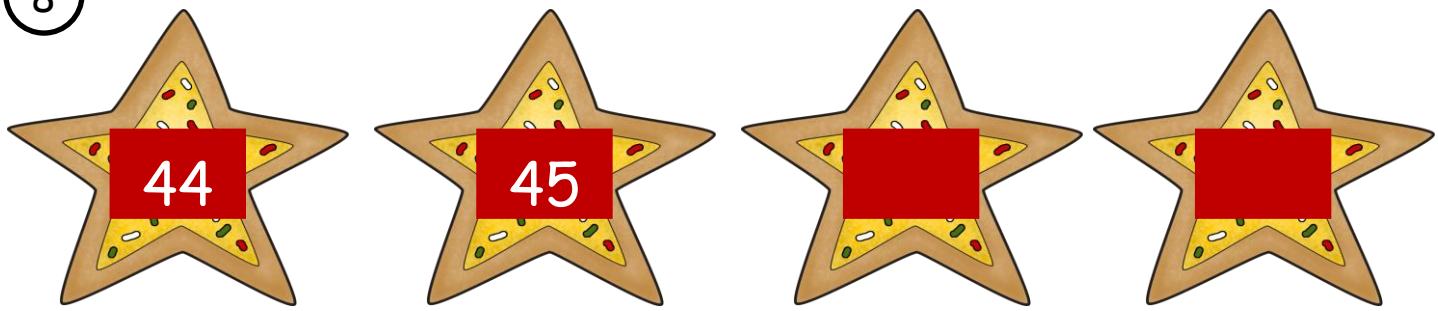

Name: _____

What's Missing?

1

10		12	

2

	18	19	

3

78	79		

4

		63	64

5

21			24

6

51		53	

7

97		99	

8

44	45		

www.HaveFunTeaching.com

Blank 100's Board

www.HaveFunTeaching.com

100's Board

1	2	3	4	5	6	7	8	9	10
11	12	13	14	15	16	17	18	19	20
21	22	23	24	25	26	27	28	29	30
31	32	33	34	35	36	37	38	39	40
41	42	43	44	45	46	47	48	49	50
51	52	53	54	55	56	57	58	59	60
61	62	63	64	65	66	67	68	69	70
71	72	73	74	75	76	77	78	79	80
81	82	83	84	85	86	87	88	89	90
91	92	93	94	95	96	97	98	99	100

www.HaveFunTeaching.com