Name: _____

Fractions - Halves and Thirds and Fourths

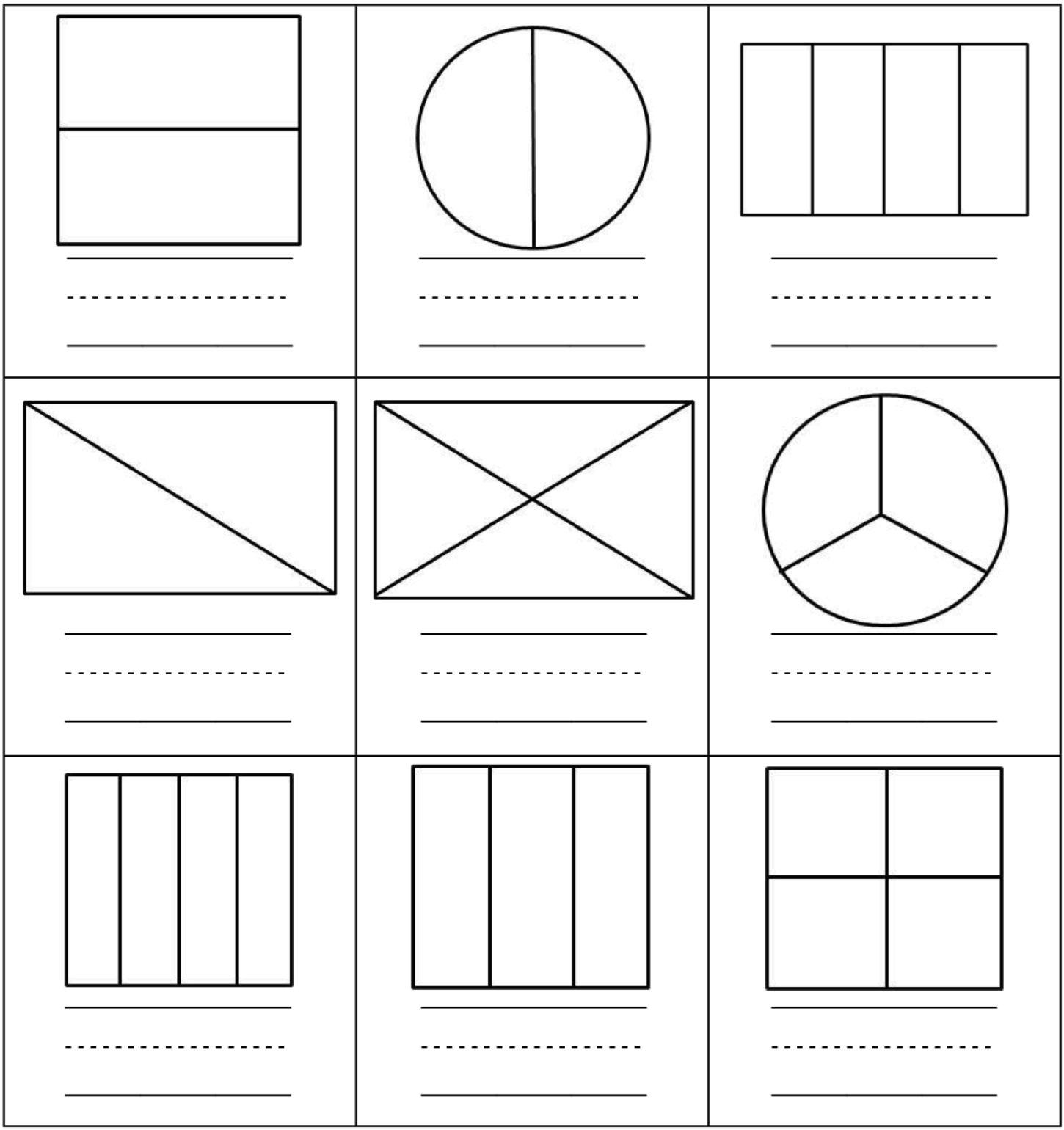

Directions: Write the word **halves**, **thirds,** or **fourths** under each picture to tell if the shape is spilt into halves or thirds.

© www.HaveFunTeaching.com