Name: _____

Day and Night

Directions: Look at the earth on its axis in each picture below. Write whether the area with the X is experiencing daytime or nighttime.

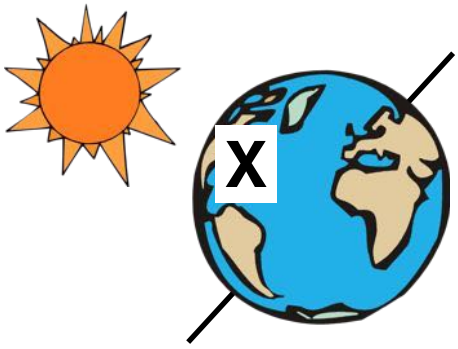

_____

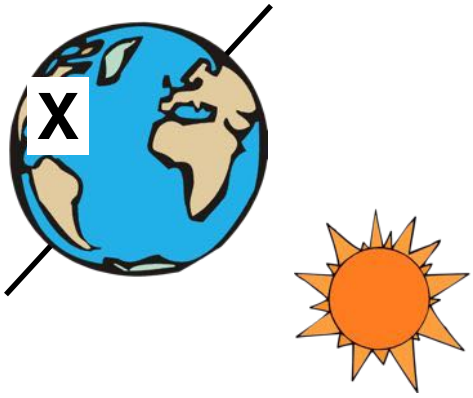

_____

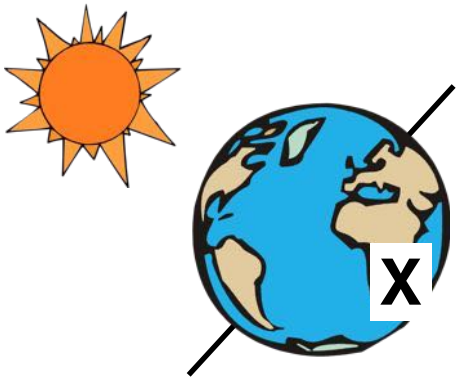

_____

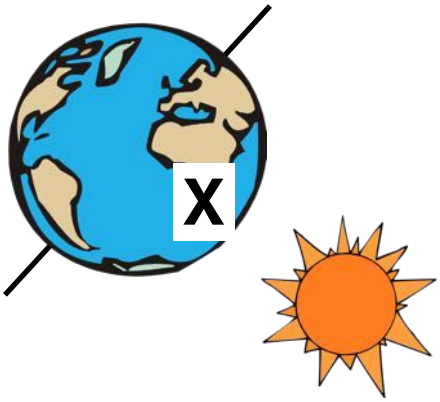

_____

Write about something you might do during the daytime and something you might do during the nighttime.

_____

_____

_____

©www.HaveFunTeaching.com