Name: _____

Snowman Math

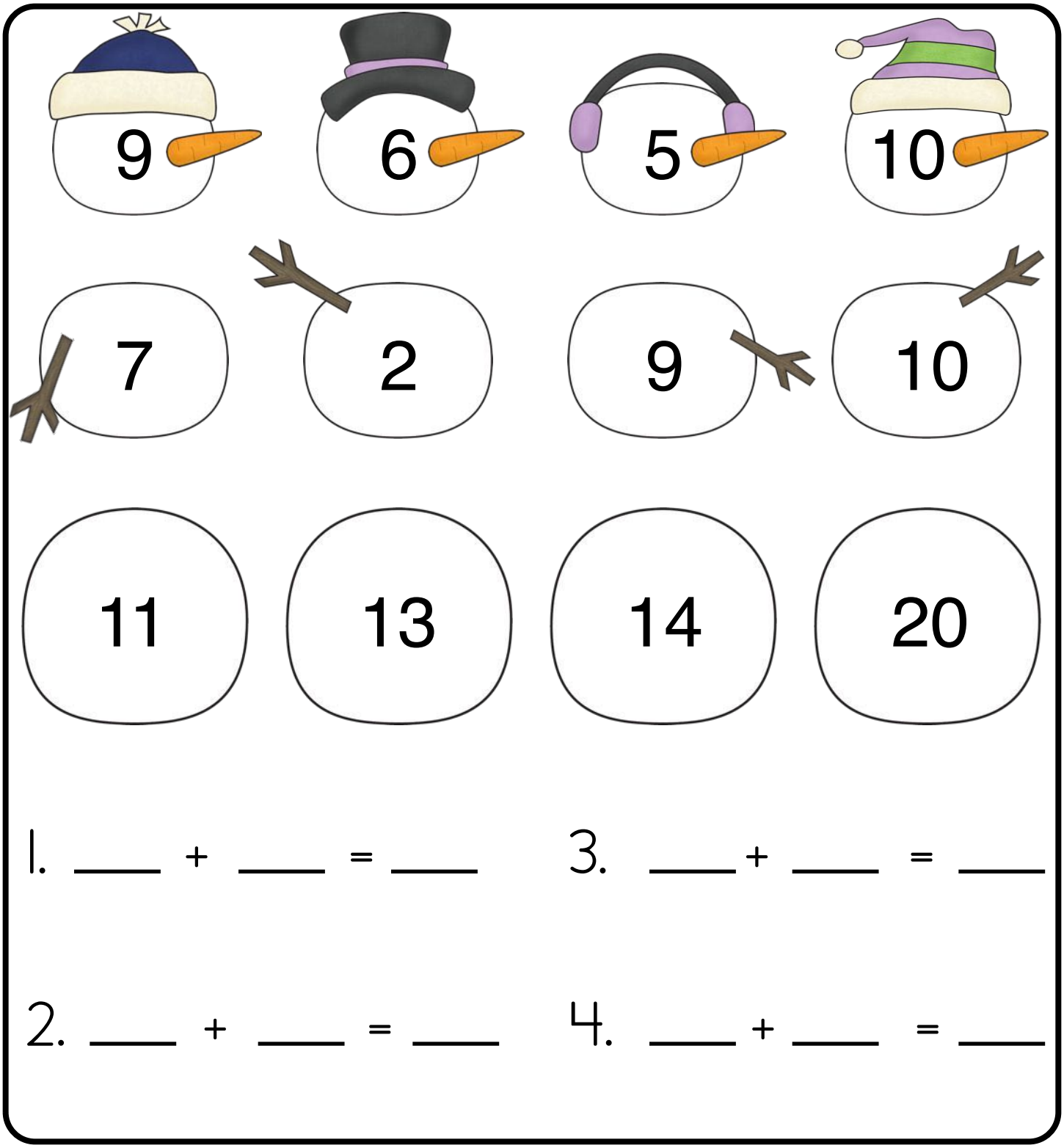

Directions: Correctly connect each snowman's head and body to the proper bottom! Then, write each number model created by each new, whole snowman.

1. ___ + ___ = ___

2. ___ + ___ = ___

3. ___ + ___ = ___

4. ___ + ___ = ___

©www.HaveFunTeaching.com