Summer Graphing

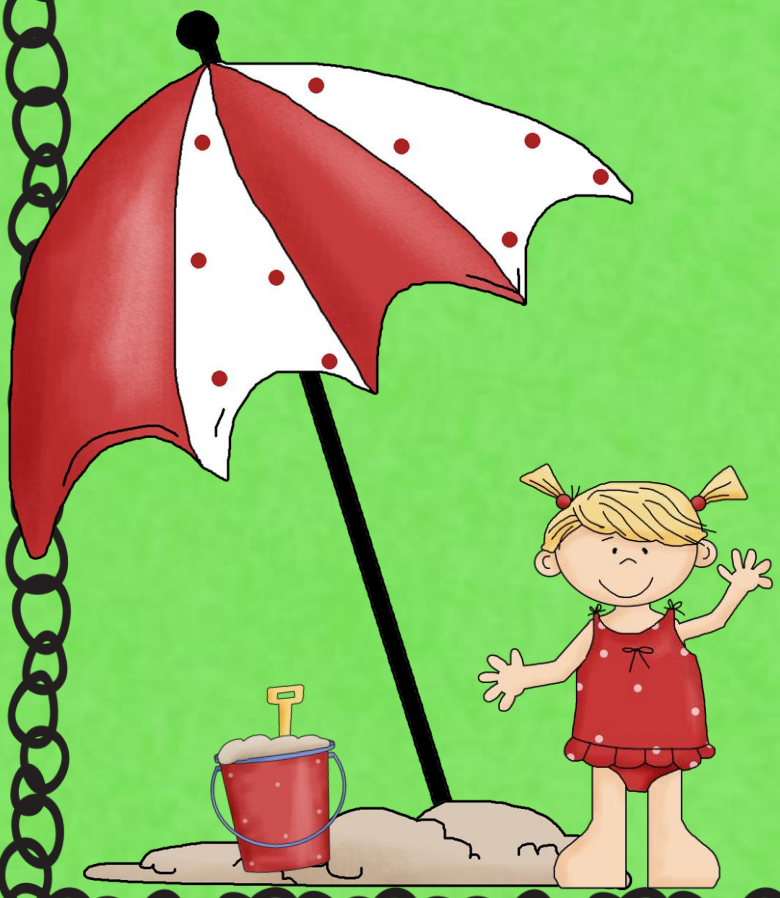

www.HaveFunTeaching.com

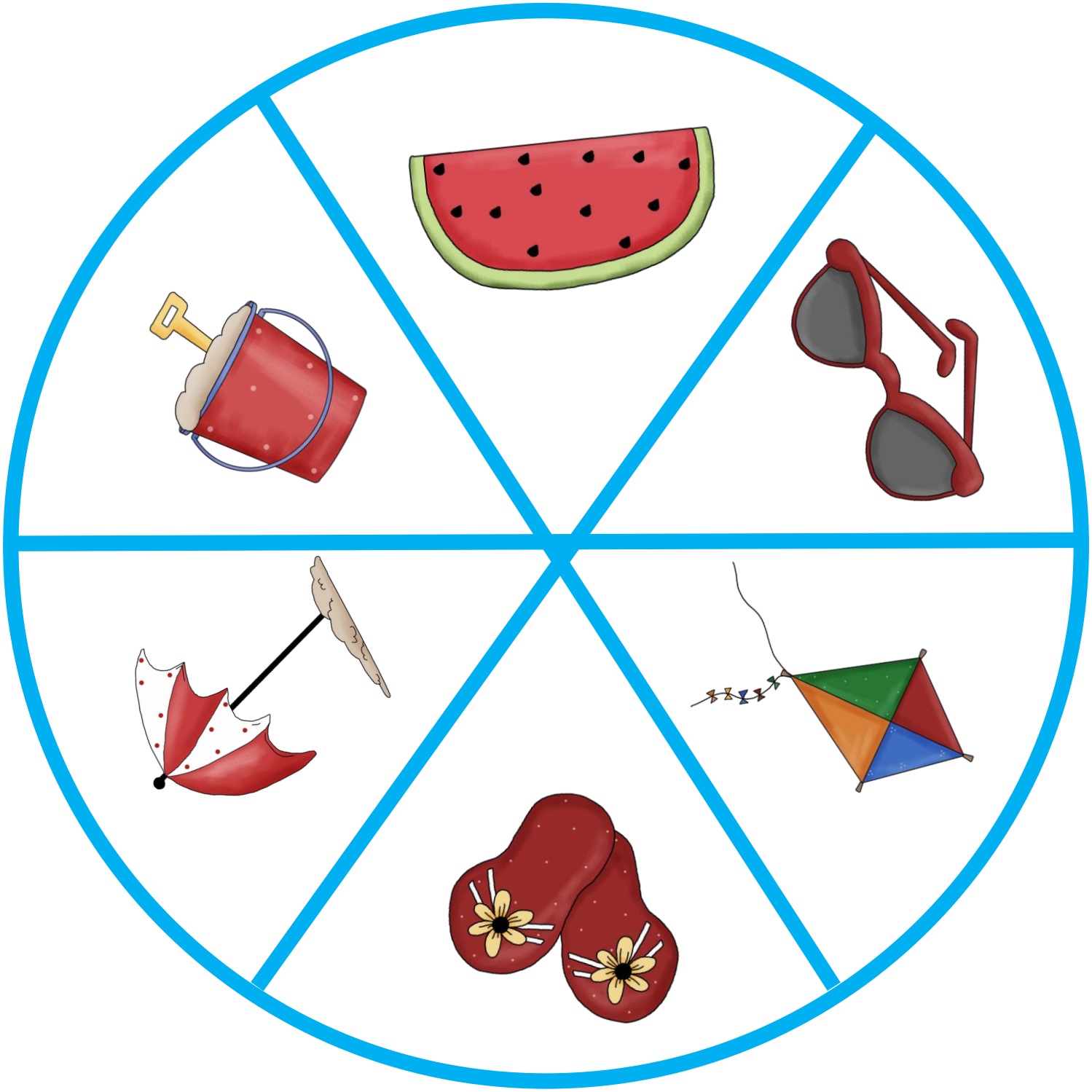

Graphics • Scrappin Doodles

Summer Time

Name: _____

Spin the spinner 20 times. Each time you spin, put a tally next to the picture. After 20 spins, answer the questions.

Picture	tally	#
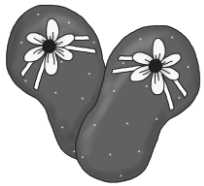		
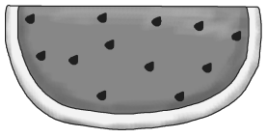		
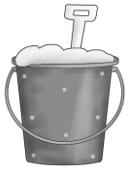		
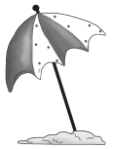		
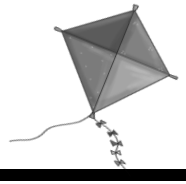		
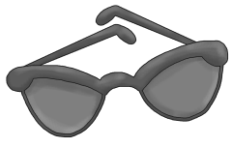		

1. How many times did the spinner land on the watermelon?

   _____

2. How many times did the spinner land on the sunglasses?

   _____

3. Did it land on the sunglasses more or the watermelon?

   _____

www.HaveFunTeaching.com

www.HaveFunTeaching.com

Name: _____

Summer Spin & Graph

10						
9						
8						
7						
6						
5						
4						
3						
2						
1						
	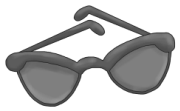	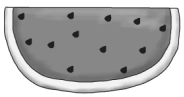	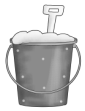	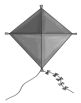	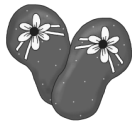	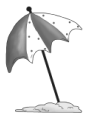

Name: _____

Summer Time

1.

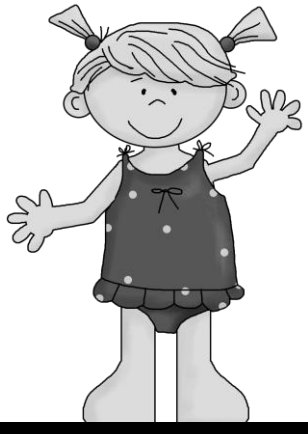

How many times did the spinner land on the watermelon?

   _____

2. How many times did the spinner land on the sunglasses?

   _____

3. Did the spinner land on the sunglasses more or the watermelon?

   _____

4. How many times did the spinner land on the kite?

   _____

5. How many times did the spinner land on the flip flops?

   _____

6. Did it land on the kite more or the flip flops?

   _____